CP

Fichier

Exercices 4

(Modules 22 à 24)

La méthode heuristique de mathématiques

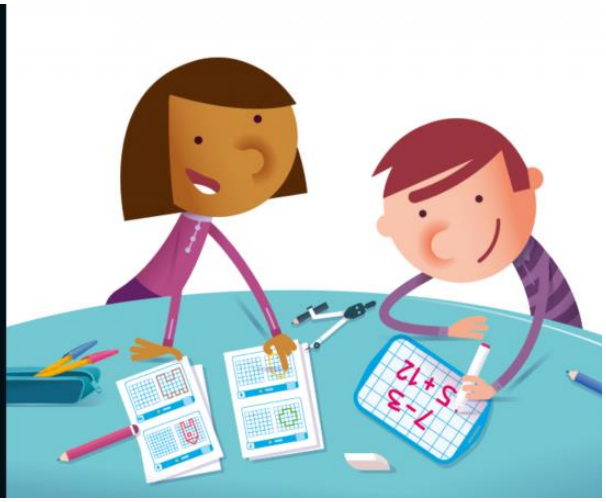

M22

Exercice : Complète

60	61		…	…	…	65	…	…	…	69
…	71		72	…	…	…	76	…	78	…
80	…		…	83	…	…	…	87	…	…
…	91		…	…	94	…	96	…	…	99

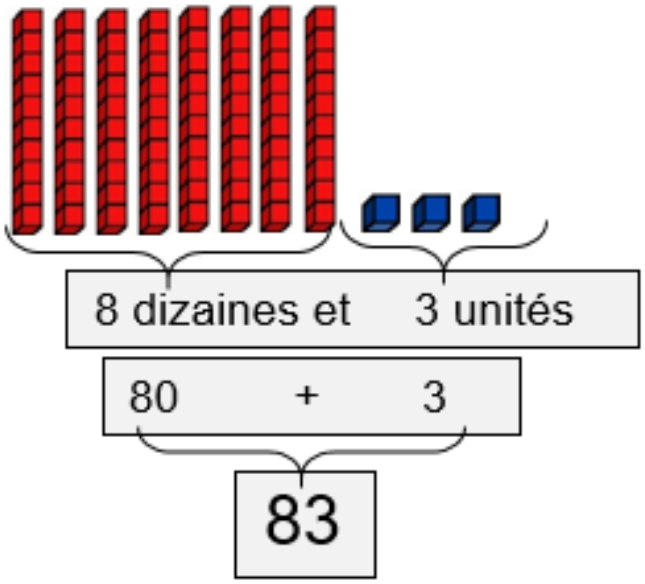

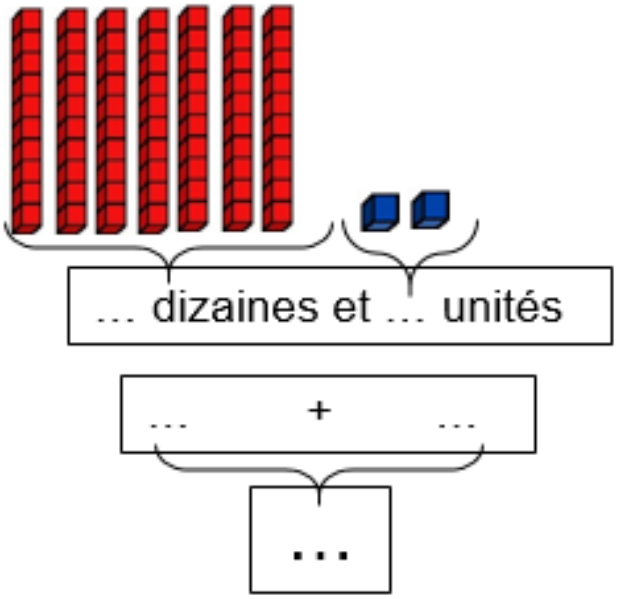

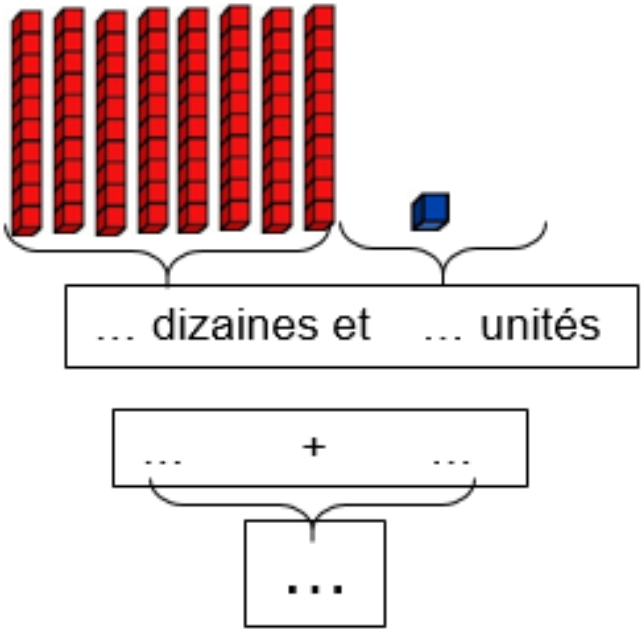

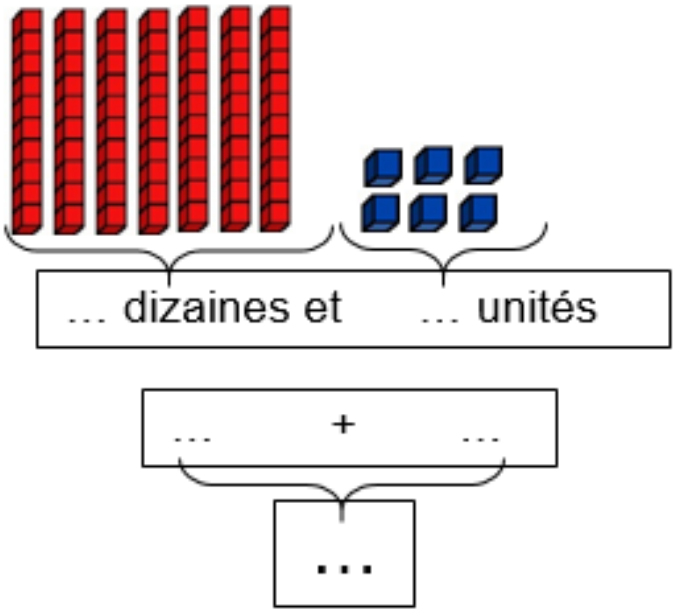

Exercice : Refais comme le modèle

M23 :

Exercice 1

Complète :

48 = 40 + …

64 = 60 + …

70 = 60 + …

60 = 50 + …

80 = 50 + …

Exercice 2

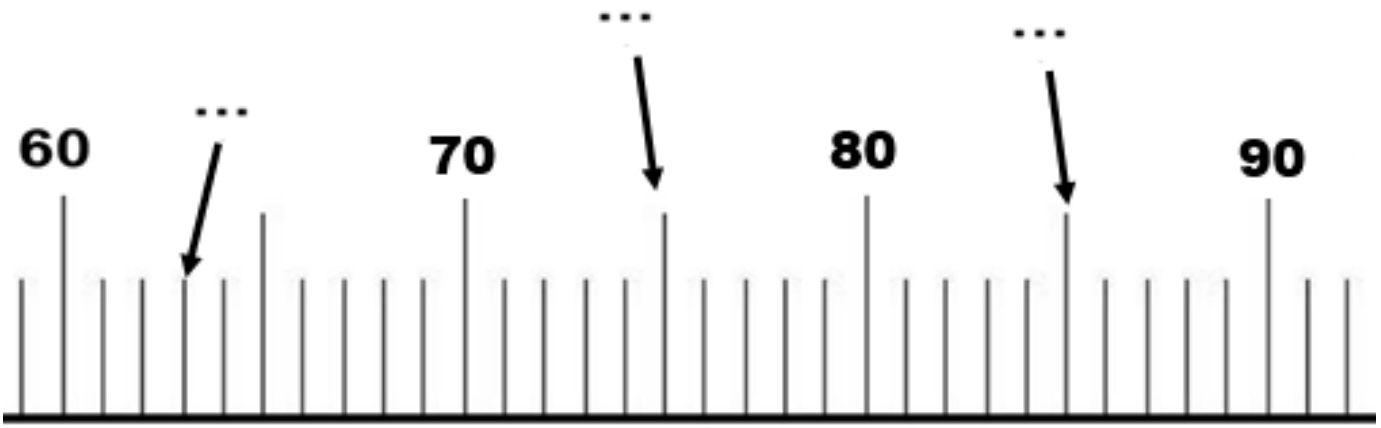

Complète :

Avec la droite graduée, calcule :

85 – 9 = …

M23 :

Calcule :

5 + 6 = …	➔	5 + 16 = …
6 + 7 = …	➔	6 + 17 = …
7 + 8 = …	➔	7 + 18 = …
8 + 9 = …	➔	8 + 19 = …
6 + 7 + 4 = …	➔	16 + 17 + 4 = …

M23 :

Entoure la somme correspondante.

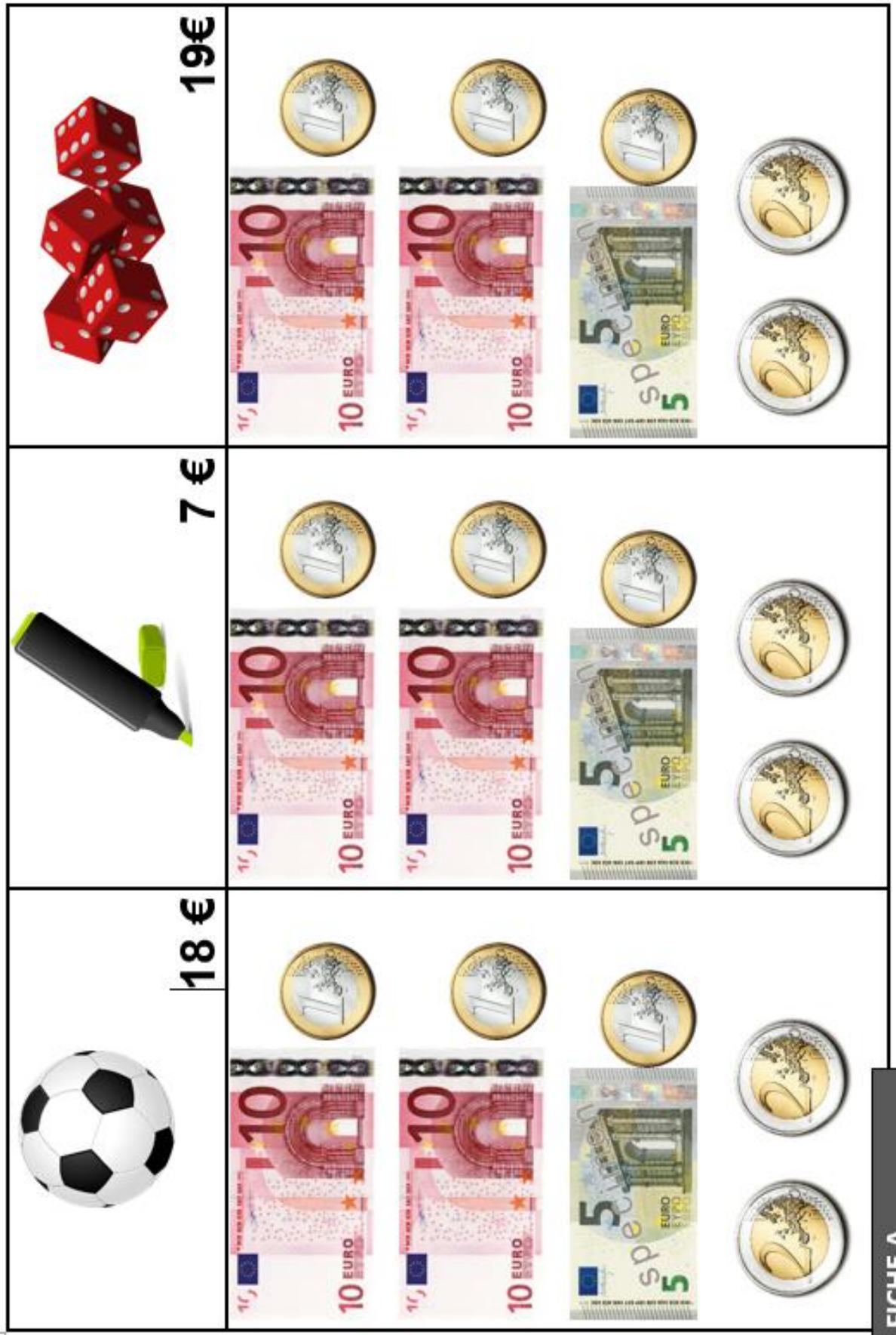

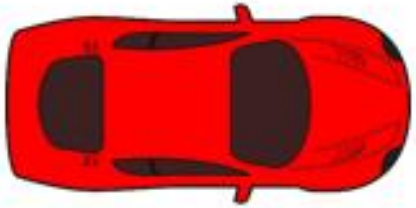

46€

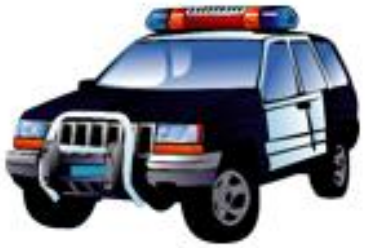

52€

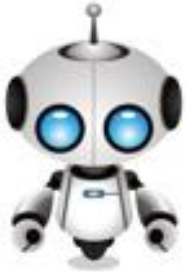

61€

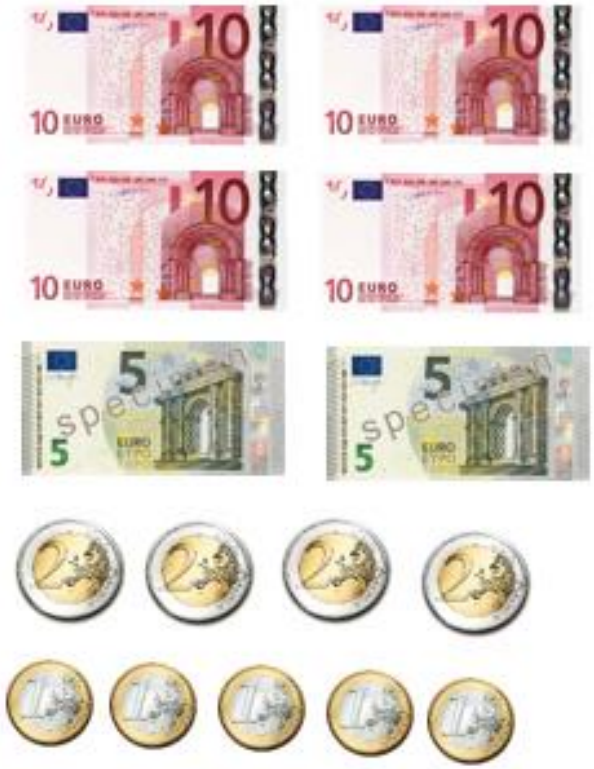

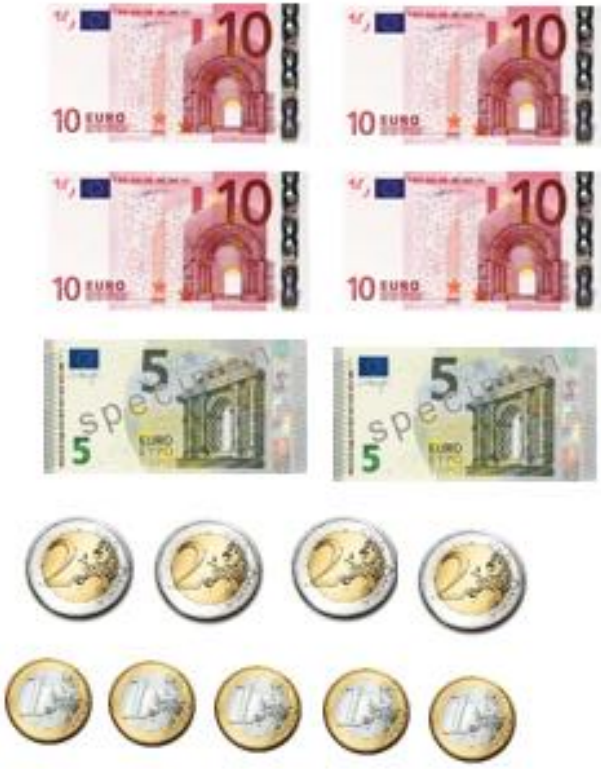

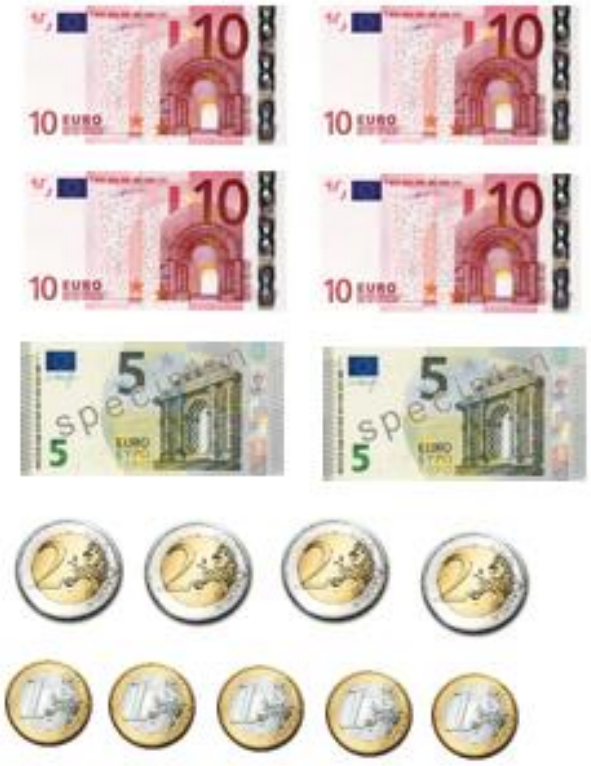

FICHE B

M23 :

Combien ?

Feuille A :

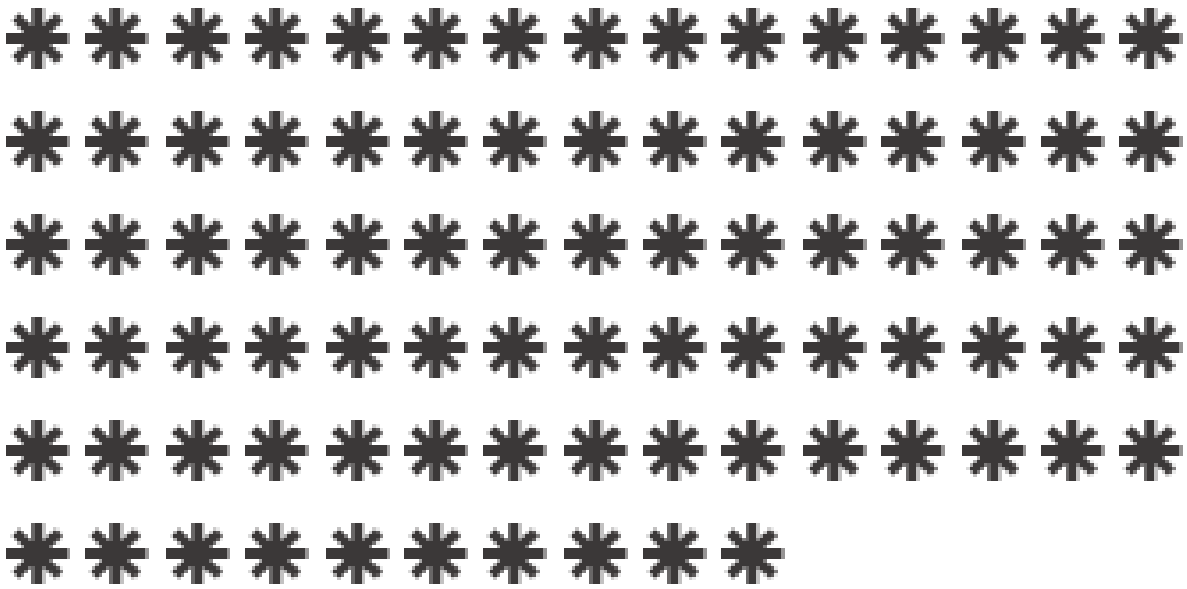

Feuille B :

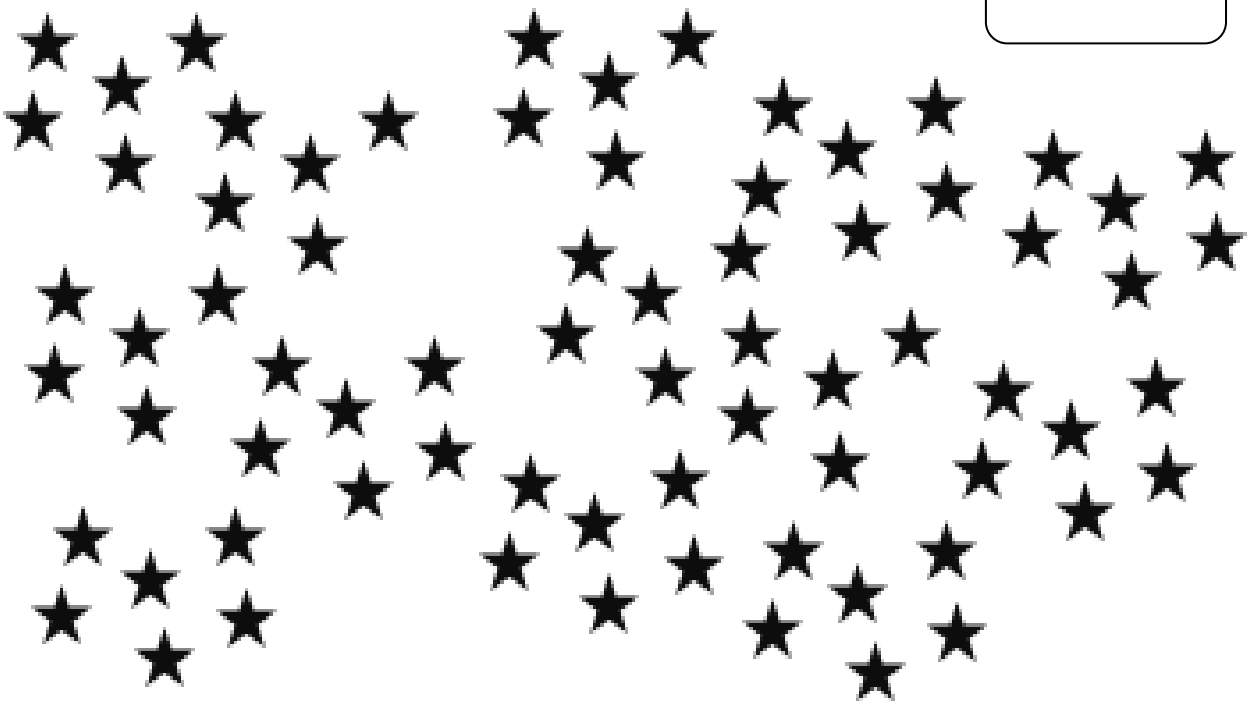